Représentation de FRACTIONS 6

Correction

Colorie chaque figure pour représenter la fraction donnée :

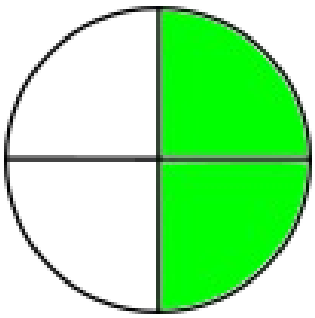

$\frac{1}{2}$

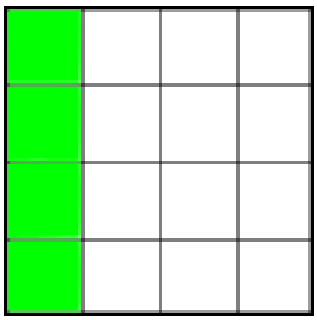

$\frac{1}{4}$

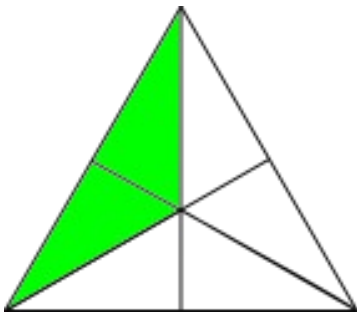

$\frac{1}{3}$

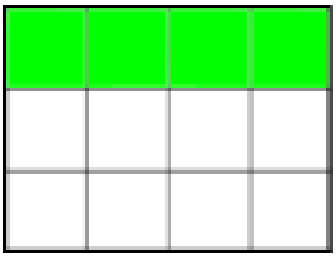

$\frac{1}{3}$

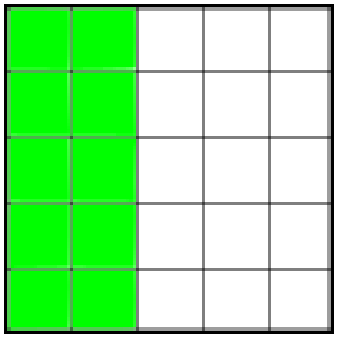

$\frac{2}{5}$

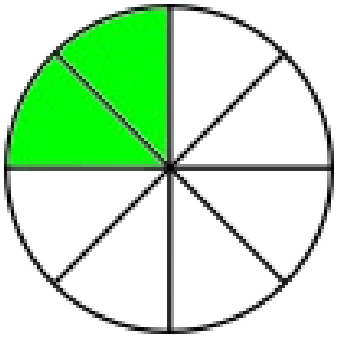

$\frac{1}{4}$

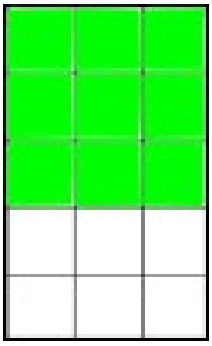

$\frac{3}{5}$

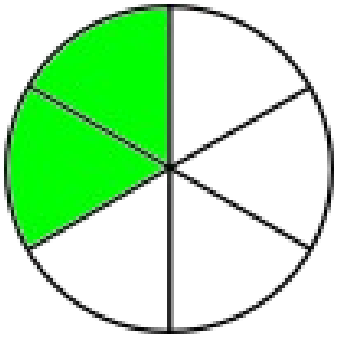

$\frac{1}{3}$

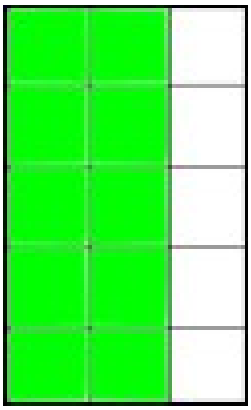

$\frac{2}{3}$

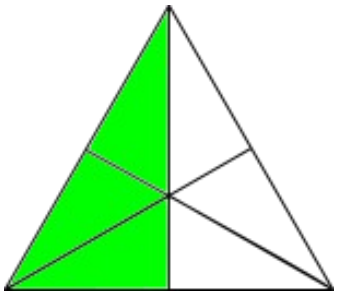

$\frac{1}{2}$

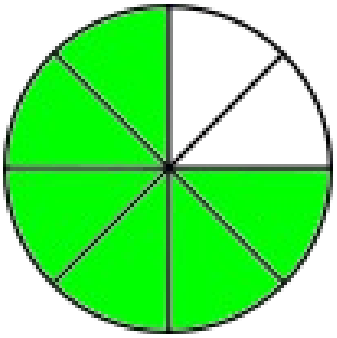

$\frac{3}{4}$

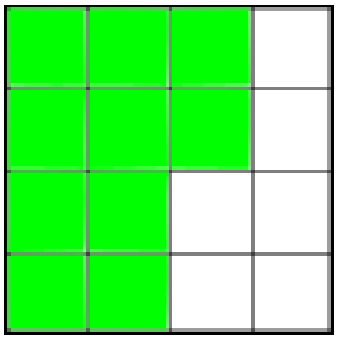

$\frac{5}{8}$