Représentation de FRACTIONS 3

Correction

Colorie chaque figure pour représenter la fraction donnée :

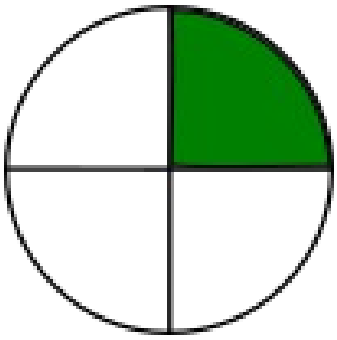

$\frac{1}{4}$

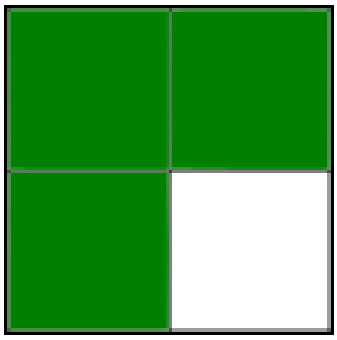

$\frac{3}{4}$

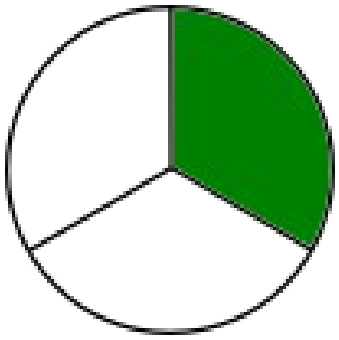

$\frac{1}{3}$

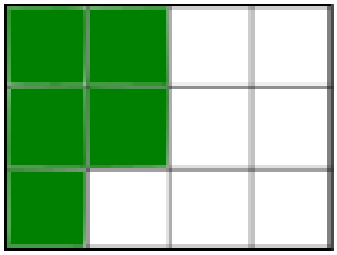

$\frac{5}{12}$

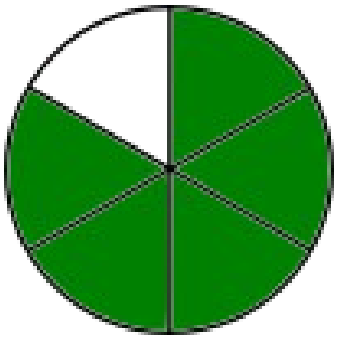

$\frac{5}{6}$

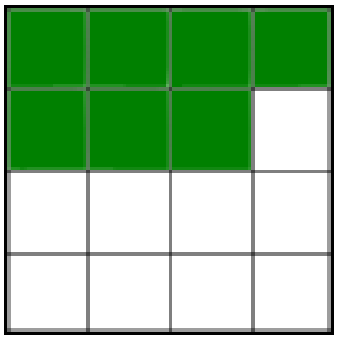

$\frac{7}{16}$

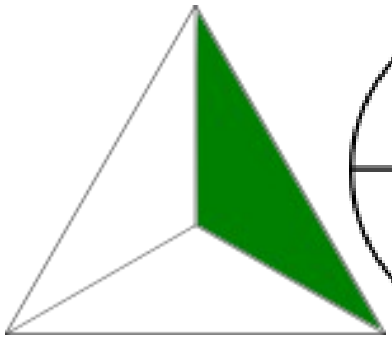

$\frac{1}{3}$

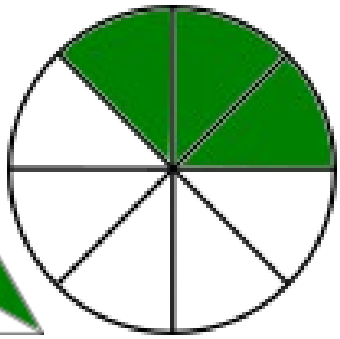

$\frac{3}{8}$

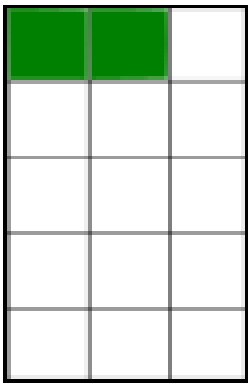

$\frac{2}{15}$

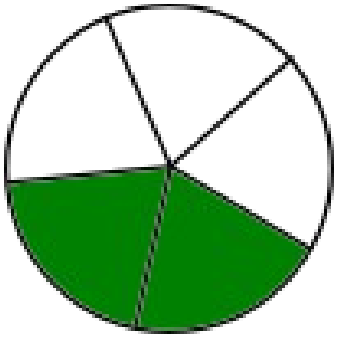

$\frac{2}{5}$

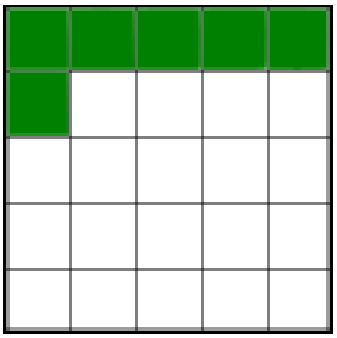

$\frac{6}{25}$

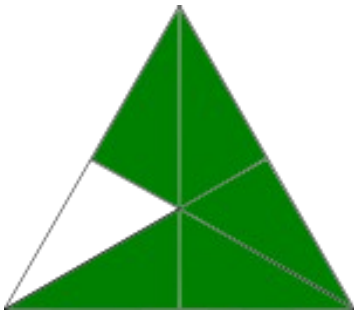

$\frac{5}{6}$